Investigation Two: How much sea ice?

Check for understanding: Which Angle?

Light from the Sun

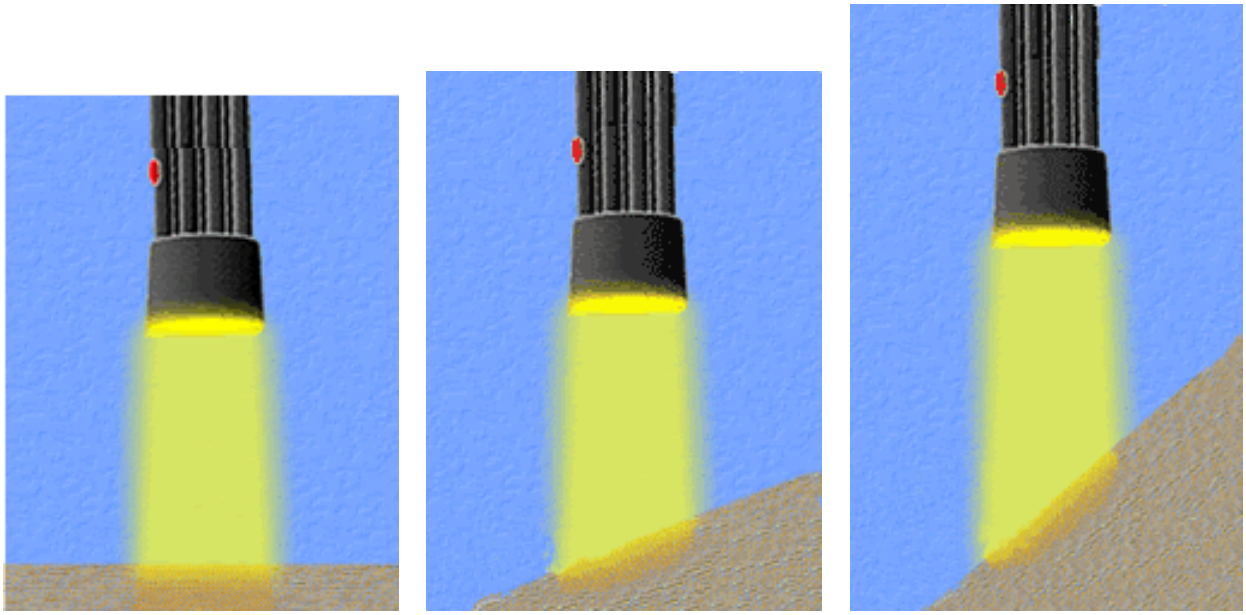

Surface of the Earth

1 2 3

1. Choose the diagram that best answers this question:

At which angle will the paper heat up the most?

2. Explain your answer.